Junior Maths Mastery Challenge 2024

Paper K

Student Name: _____

Student No.: _____

DO NOT OPEN THIS BOOKLET UNTIL INSTRUCTED.

Read the instructions on the **answer sheet** and fill in your **name**, **school** and **other information**.

Record your answers in your **answer sheet**.

You have **45 minutes** to answer all 15 questions.

Seriously Addictive Maths

Junior Maths Mastery Challenge (2024)

/ 50

Paper K

Section A (30 marks)

Questions 1 to 10 carry 3 marks each.

1.

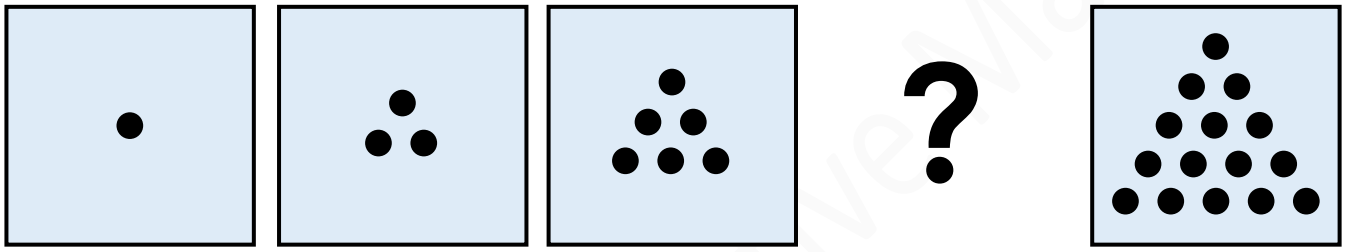

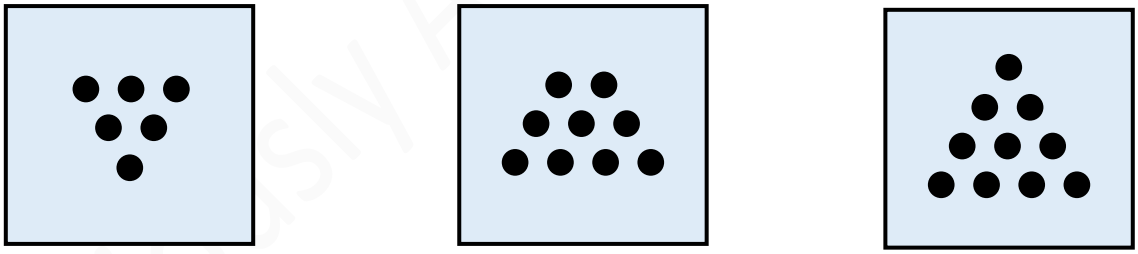

Study the pattern below.

Which is the missing card?

(A) (B) (C)

Copyright © Seriously Addictive Learning Centre Pte Ltd. All rights reserved. No part of this publication may be reproduced in whole or in part, or stored in a retrieval system, or transmitted in any form or by any means, electronic, mechanical, photocopying, recording, or otherwise without the written permission of the copyright owner.

2. Which is correct?

(A)

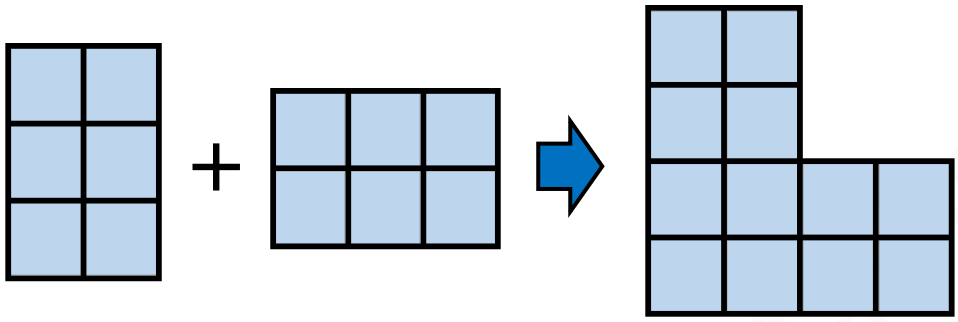

(B)

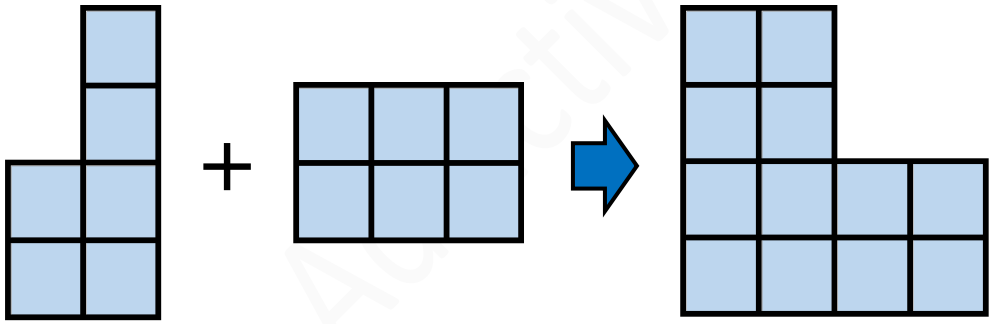

(C)

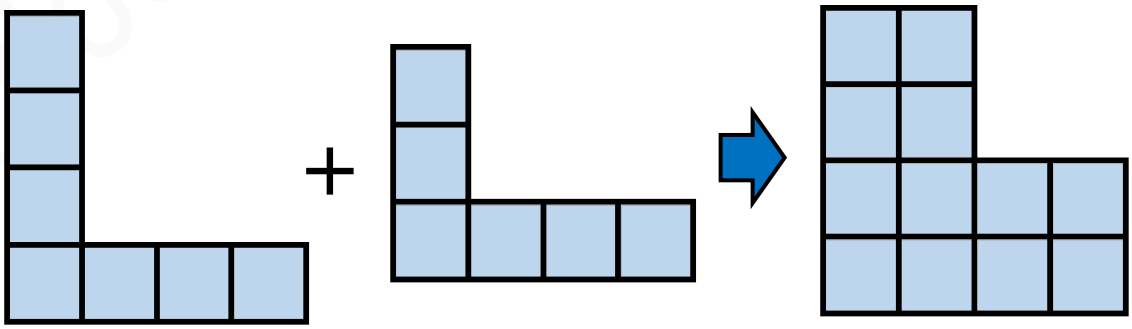

Copyright © Seriously Addictive Learning Centre Pte Ltd. All rights reserved. No part of this publication may be reproduced in whole or in part, or stored in a retrieval system, or transmitted in any form or by any means, electronic, mechanical, photocopying, recording, or otherwise without the written permission of the copyright owner.

3.

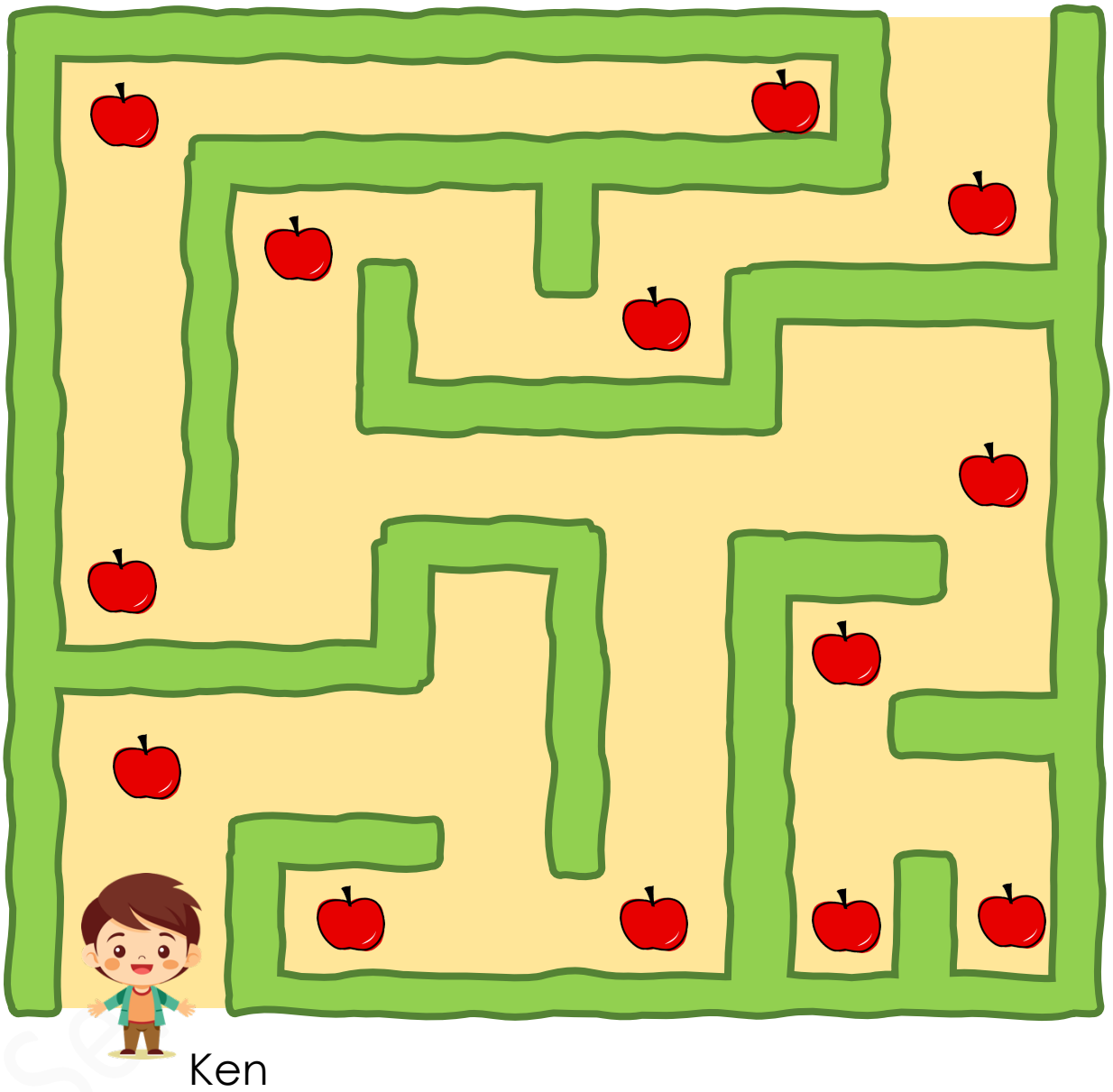

Help Ken find the shortest way through the maze. How many apples does he get?

(A) 5 (B) 6 (C) 7

Copyright © Seriously Addictive Learning Centre Pte Ltd. All rights reserved. No part of this publication may be reproduced in whole or in part, or stored in a retrieval system, or transmitted in any form or by any means, electronic, mechanical, photocopying, recording, or otherwise without the written permission of the copyright owner.

4.

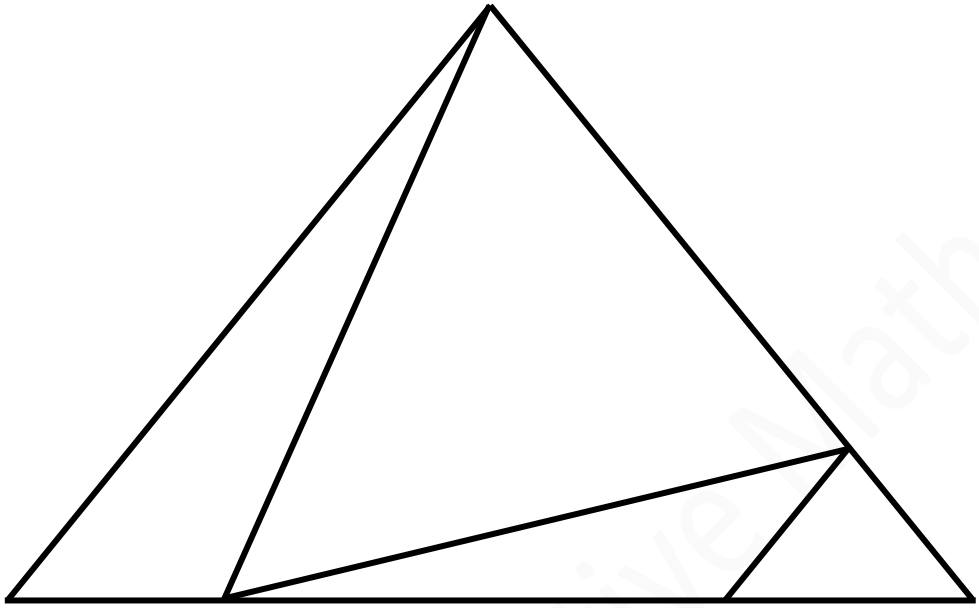

How many triangles are there?

(A) 5 (B) 6 (C) 7

Copyright © Seriously Addictive Learning Centre Pte Ltd. All rights reserved. No part of this publication may be reproduced in whole or in part, or stored in a retrieval system, or transmitted in any form or by any means, electronic, mechanical, photocopying, recording, or otherwise without the written permission of the copyright owner.

5.

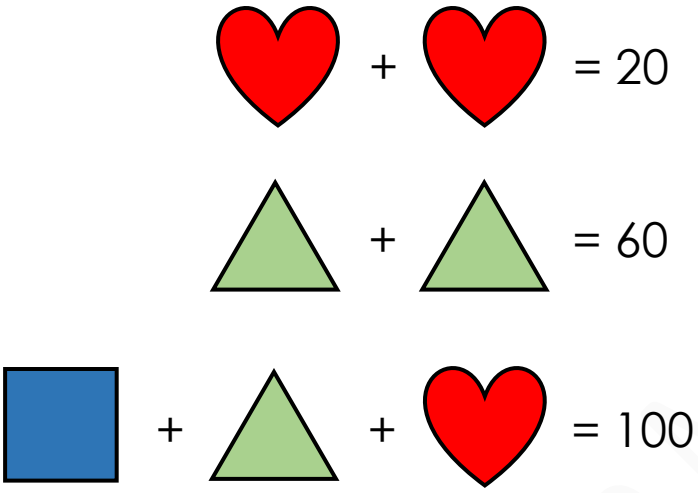

Each shape is a number.

What number is 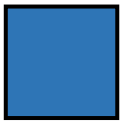 ?

(A) 50 (B) 60 (C) 70

Copyright © Seriously Addictive Learning Centre Pte Ltd. All rights reserved. No part of this publication may be reproduced in whole or in part, or stored in a retrieval system, or transmitted in any form or by any means, electronic, mechanical, photocopying, recording, or otherwise without the written permission of the copyright owner.

6.

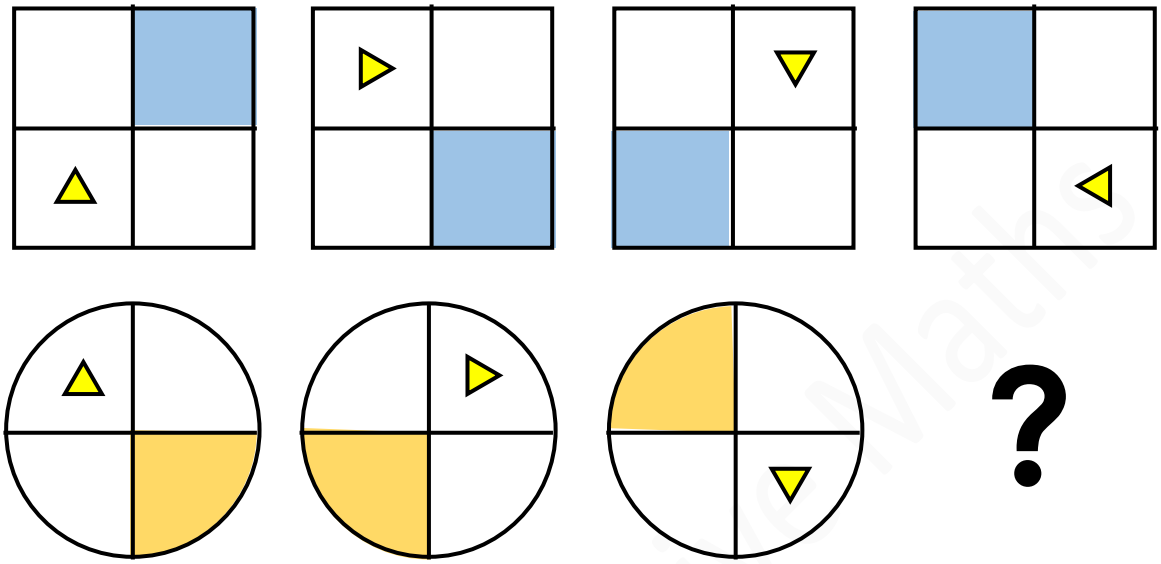

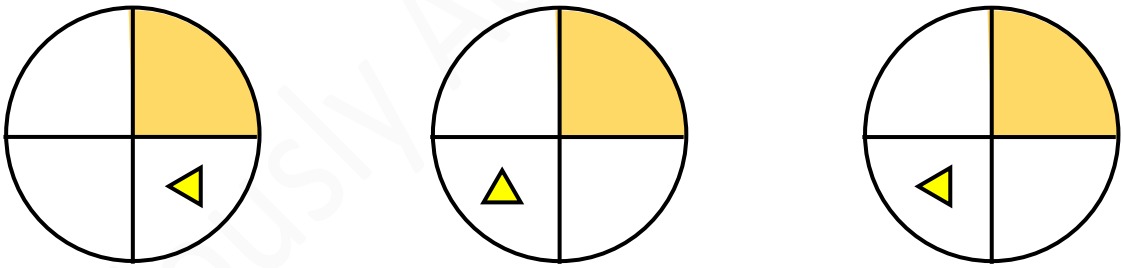

Study the pattern below.

What comes next in the pattern?

(A) (B) (C)

Copyright © Seriously Addictive Learning Centre Pte Ltd. All rights reserved. No part of this publication may be reproduced in whole or in part, or stored in a retrieval system, or transmitted in any form or by any means, electronic, mechanical, photocopying, recording, or otherwise without the written permission of the copyright owner.

7.

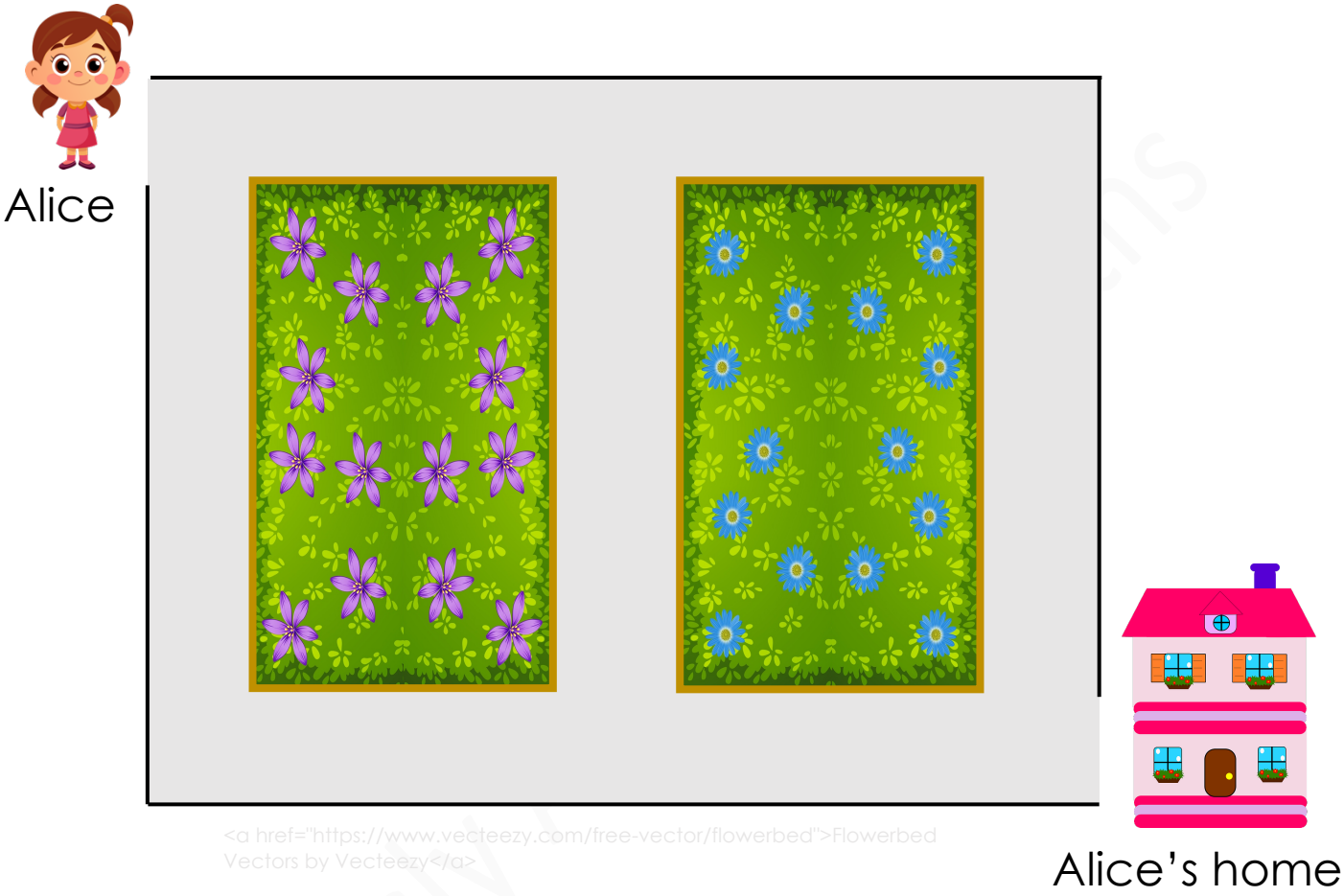

How many different ways can Alice walk home? She cannot step on the flowers.

Flowerbed Vectors by Vecteezy

(A) 2 (B) 3 (C) 4

Copyright © Seriously Addictive Learning Centre Pte Ltd. All rights reserved. No part of this publication may be reproduced in whole or in part, or stored in a retrieval system, or transmitted in any form or by any means, electronic, mechanical, photocopying, recording, or otherwise without the written permission of the copyright owner.

8.

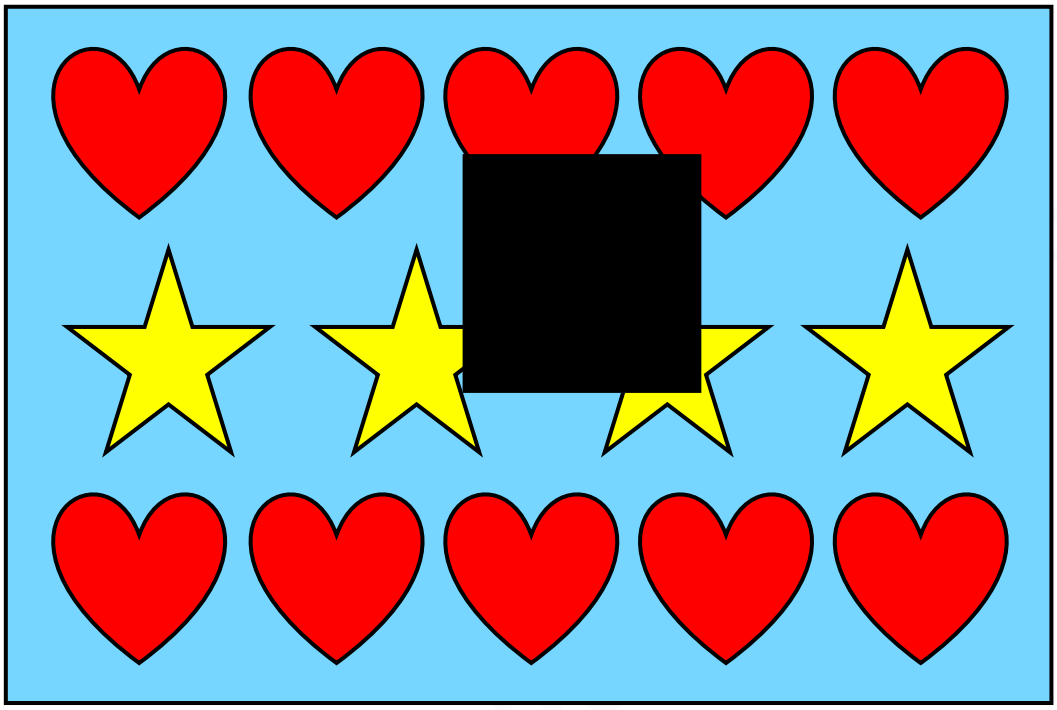

Look at the picture.

Which piece fits in the picture?

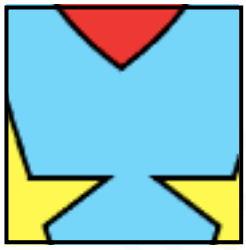

(A)

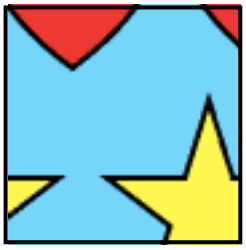

(B)

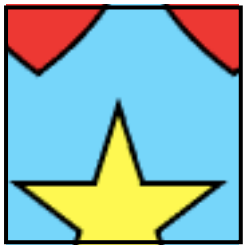

(C)

Copyright © Seriously Addictive Learning Centre Pte Ltd. All rights reserved. No part of this publication may be reproduced in whole or in part, or stored in a retrieval system, or transmitted in any form or by any means, electronic, mechanical, photocopying, recording, or otherwise without the written permission of the copyright owner.

9. Study the number pattern below.

1 3 5 1 3 5 1 3 5 1...
1st

What is the 16th number?

(A) 1 (B) 3 (C) 5

10. There are 13 pupils in a group.
2 of them have the same birthday month.
Is this correct?

(A) Yes (B) No (C) Maybe

Copyright © Seriously Addictive Learning Centre Pte Ltd. All rights reserved. No part of this publication may be reproduced in whole or in part, or stored in a retrieval system, or transmitted in any form or by any means, electronic, mechanical, photocopying, recording, or otherwise without the written permission of the copyright owner.

Section B (20 marks)

Questions 11 to 15 carry 4 marks each.

11. Fill in the circles with the numbers 1 to 6.

The numbers in 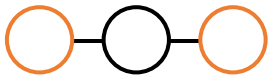 add up to 9.

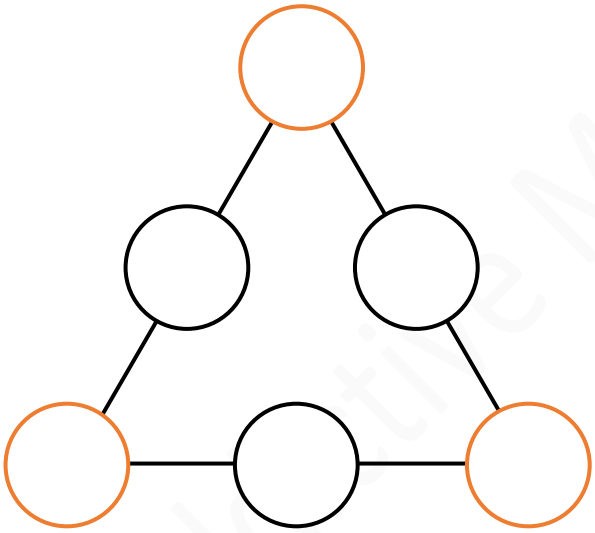

Now, add the numbers in the 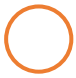 s.
What number do you get?

(A) 15 (B) 9 (C) 6

Copyright © Seriously Addictive Learning Centre Pte Ltd. All rights reserved. No part of this publication may be reproduced in whole or in part, or stored in a retrieval system, or transmitted in any form or by any means, electronic, mechanical, photocopying, recording, or otherwise without the written permission of the copyright owner.

12.

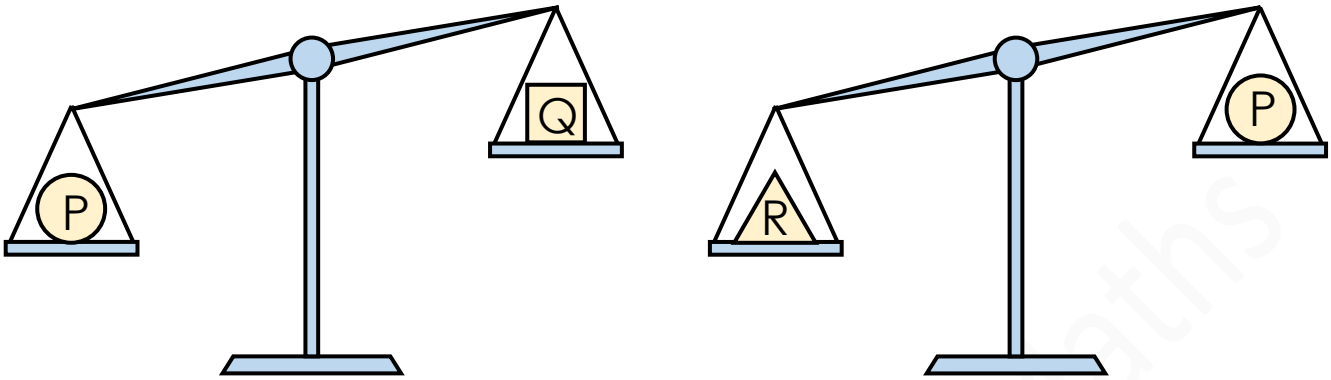

The diagram shows two weighing scales.

Which of the following is correct?

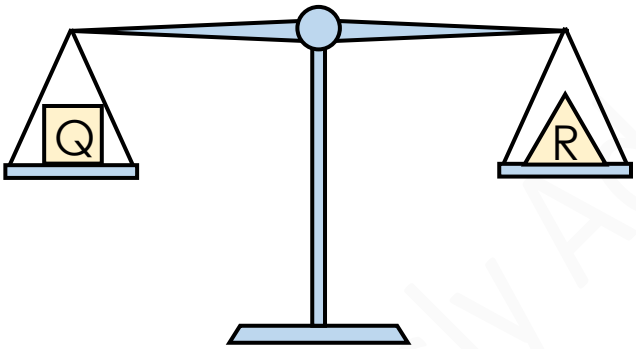

(A)

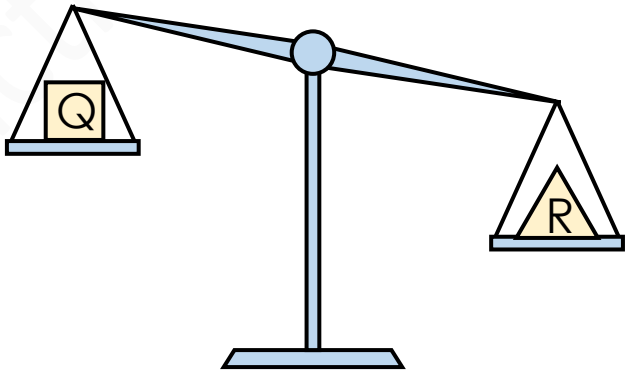

(B)

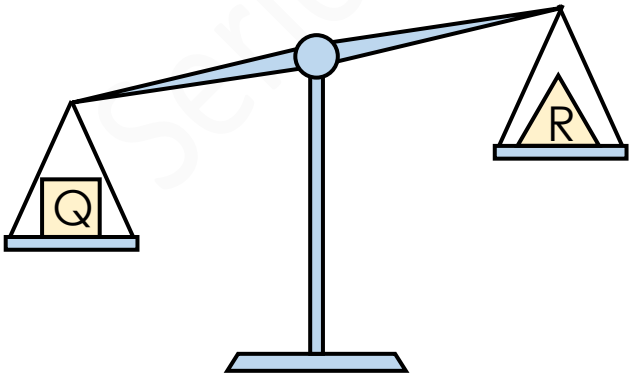

(C)

Copyright © Seriously Addictive Learning Centre Pte Ltd. All rights reserved. No part of this publication may be reproduced in whole or in part, or stored in a retrieval system, or transmitted in any form or by any means, electronic, mechanical, photocopying, recording, or otherwise without the written permission of the copyright owner.

13.

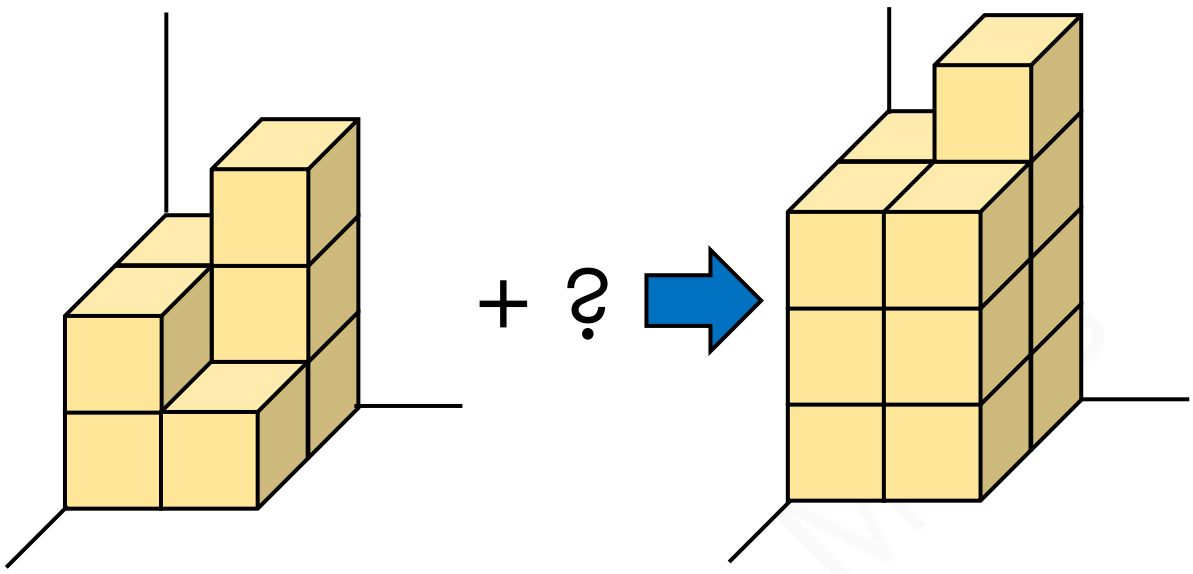

How many 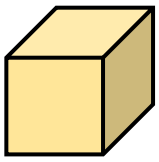 should be added?

(A) 3 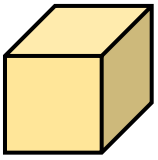

(B) 4 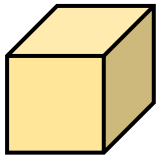

(C) 5 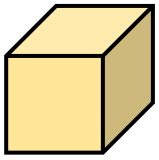

Copyright © Seriously Addictive Learning Centre Pte Ltd. All rights reserved. No part of this publication may be reproduced in whole or in part, or stored in a retrieval system, or transmitted in any form or by any means, electronic, mechanical, photocopying, recording, or otherwise without the written permission of the copyright owner.

14.

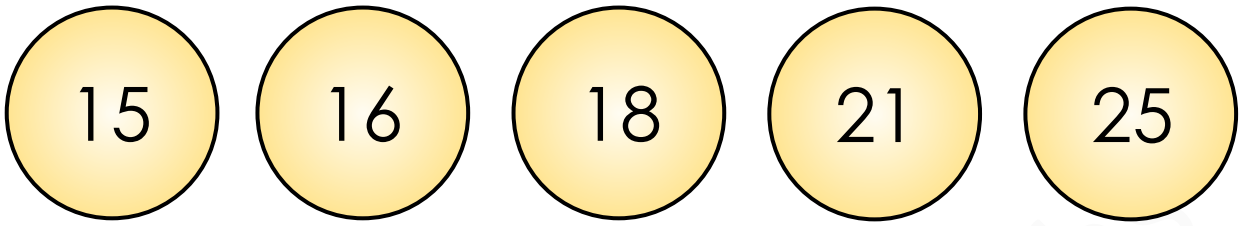

What number comes next in the pattern?

(A) 28 (B) 29 (C) 30

Copyright © Seriously Addictive Learning Centre Pte Ltd. All rights reserved. No part of this publication may be reproduced in whole or in part, or stored in a retrieval system, or transmitted in any form or by any means, electronic, mechanical, photocopying, recording, or otherwise without the written permission of the copyright owner.

15.

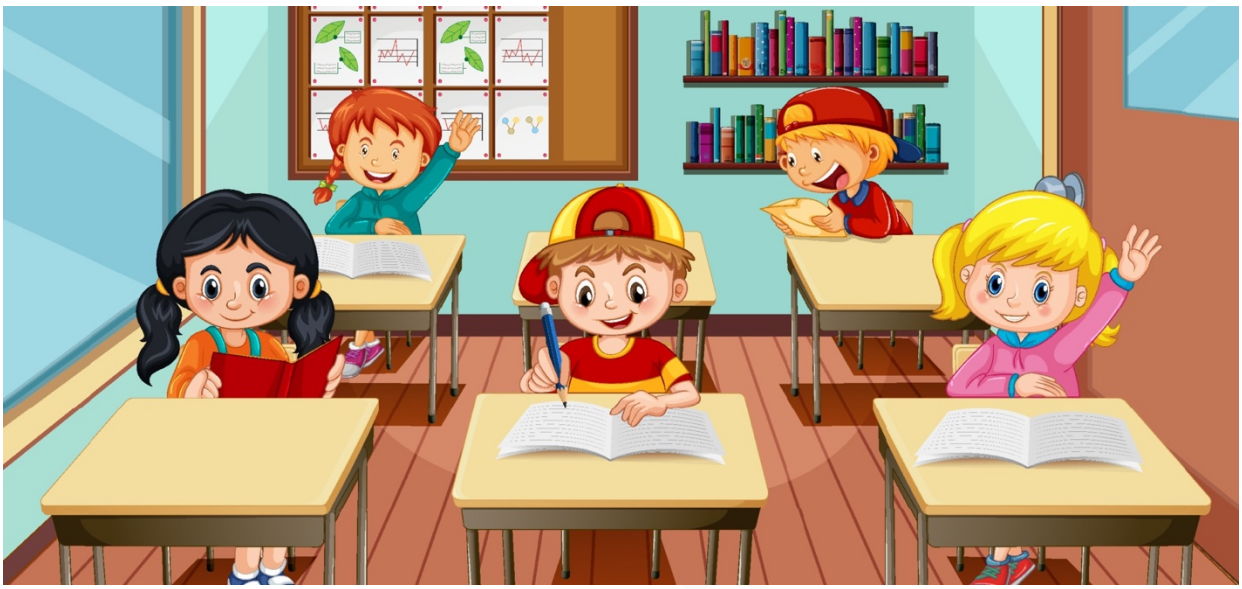

The picture shows 2 boys, Steve and Paul, and 3 girls, Alice, Sally and Jane.

Classroom Vectors by Vecteezy

Alice sits behind Jane.
Steve sits beside Sally.
Which statement below is **not** correct?

(A) Steve sits beside Jane.
(B) Jane sits beside Paul.
(C) Paul sits behind Sally.

END OF PAPER

Copyright © Seriously Addictive Learning Centre Pte Ltd. All rights reserved. No part of this publication may be reproduced in whole or in part, or stored in a retrieval system, or transmitted in any form or by any means, electronic, mechanical, photocopying, recording, or otherwise without the written permission of the copyright owner.

Seriously Addictive Maths

BLANK PAGE